SOCHE ADVENTIST PRIMARY SCHOOL

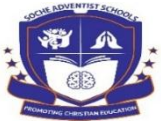

2023/24 END OF TERM ONE EXAMINATIONS

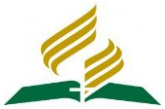

STANDARD 8

EXPRESSIVE ARTS

(100 marks)

Time Allowed: $2\frac{1}{4}$ hours

Wednesday, 13th December, 2023 **8:00 – 10:15 am**

Name of Candidate: _____

(Surname First)

Instructions

1. **This paper contains 10 pages. Please check.**
2. This paper has two sections A and B.
3. Section A consists of 30 multiple choice questions carrying 1 mark each. Encircle a letter of your choice representing the right answer to each question.
4. Section B has 10 structured questions. Write your answers in the spaces provided at the end of each question. The maximum number of marks for each answer is indicated against the question.
5. Answer all questions.
6. Remember, cheating is evil before God.

©2023 SAPSE turn over

SECTION A
EXPRESSIVE ARTS

Multiple choice *(30 marks)*

1. What do you call the leadership style where only leader's voice counts?
   a. Laissez fair
   b. Despotism
   c. Democracy
   d. Monarchy

2. The following are dances that promote gender equality except:
   a. Ngoma
   b. Mganda
   c. Tchopa
   d. Chimtali

3. Which of the following artic activities involves verbal form of communication?
   a. Drawing
   b. Carving
   c. Singing
   d. Molding

4. Which way of communicating messages makes issues realistic and more meaningful?
   a. Singing
   b. Role play
   c. Using pictures
   d. Using posters

5. Mirroring activities are activities that:
   a. Are done following music
   b. Are created by learners
   c. Are done imitating the leader
   d. Are done following a definite pattern

6. Which of the following is no across cutting issue?
   a. Gender
   b. Child labor
   c. HIV and AIDS
   d. Traditional dances

7. How many players make a team of football?
   a. 11
   b. 10
   c. 7
   d. 8

8. Which of the following is a basic skill in both football and netball?

Study the illustration below and answer the question that follows:

9. Which of the following is a way of producing the artistic product above?
   a. Carving
   b. Weaving
   c. Molding
   d. Knitting

10. Which of the following helps to stick dye to the fabric?
   a. Water
   b. Iodine
   c. Salt
   d. Sugar

11. What is macramé?
   a. Decorative knotting
   b. Designing stitch
   c. Wall hanging
   d. Paper pattern

12. What the meaning of red color in china?
   a. Danger
   b. Blood
   c. Wedding
   d. Warning

13. The following are examples of articles that are made using dyed fiber except:

a. Hats
b. Mats
c. Bags
d. Wall hanging

14.

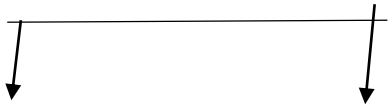

What is the meaning of the pattern marking below?

a. Cutting line
b. Place on fold of fabric
c. Stitching line
d. Place on the straight grains

Study figure 2 below and answer the following questions:

15. Identify the musical instrument.

a. Drum
b. Piano
c. Xylophone
d. Shaker

16. How the above musical instrument produce sound?

a. Beating
b. Plucking
c. Blowing
d. Shaking

17. The following are the meanings of contemporary except:

a. Outdated
b. Modern
c. Current
d. Fashionable

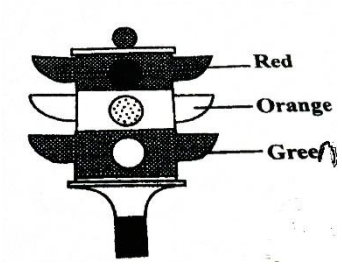

Study the drawing below and answer the questions that follow:

18. Which color tells motorists to go?

a. None of the above
b. Red
c. Orange
d. Green

19. One disadvantage of this technology is:

a. It is fast
b. It depends on electricity
c. It reduces accidents
d. It is cheap to plant

20. Which of the following is a tuned musical instrument?

a. Rasps
b. Shakers
c. Rattles
d. Guitars

21. The following are forms of carvings except _____

a. Protruding
b. Abstract
c. Stylish
d. Naturalistic

22. Which of the following is not a reason why animals move at different levels?

a. Showing their skills
b. Searching for food

c. Running away from danger
d. For recreation

Study the diagram of an artistic item below and answer question 23.

23. Which of the following is a way of decorating the item?
a. Scorching
b. Shading
c. Tattooing
d. Dying

24. Holding the sound for some time is called _____
a. Mezzo piano
b. Mezzo forte
c. Fortissimo
d. Fermata

25. How many beats are there in a half note?
a. $\frac{1}{4}$ beat
b. 2 beats
c. 4 *beats*
d. $\frac{1}{2}$ beat

26. Weaving of animal skins and shield symbolize that:
a. They were warriors
b. Sorrow
c. Purity
d. Something had gone away

27. What is the use of rasp when carving?
a. Smoothening the surface
b. For holding the wood
c. For hitting the handle of the chisel
d. For cutting the wood

28. Which dance is associated with the spirits of the dead?
a. Ngoma
b. Gule wamkulu
c. Masewe
d. Uyeni

29. Copying something and representing it in a funny way is called _____
a. Mirroring
b. Imitating
c. Mimicking
d. Singing

30. In the component of general space, which sporting activity does not need air pattern?
a. Chess
b. Netball
c. Jumping
d. Table tennis

SECTION B
STRUCTURED QUESTIONS *(70 marks)*

Answer all questions in this section.

31. A) What is the difference between personal and general space?

_____

_____

_____

B) Write two problems that can be experienced if you do not create enough space for your space and others?

i. _____

ii. _____

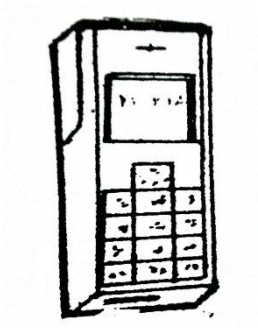

Figure below is diagram of a modern means of communication. Use it to answer question 32.

32. A) Identify the means of communication.

_____

B) Give one advantage of this technology of communication.

_____

C) State any two disadvantages of this modern technology to people living in rural areas.

i. _____

ii. _____

33. A) Mention any two places where learners learn traditional dances that convey cultural messages.

i. _____

ii. _____

B) What name is given to musical instrument which produces one pitch?

_____

34. A) List two materials used to make a garment.

i. _____

ii. _____

B) Explain the importance of taking body measurements.

_____

C) Mention two types of stitches used to make a garment.

i. _____

ii. _____

35. A) What name is given to an official who officiate the game of athletics?

_____

B) Describe two importance of games and sports.

i. _____

ii. _____

C) Give two examples of indoor games.

i. _____

ii. _____

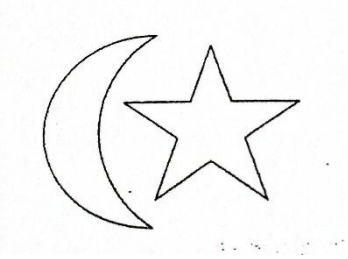

Study the figure below and answer question that follows:

36. A) What is the name of the symbol above?

_____

B) What does it represent?

_____

C) Give two forms of communication.

i. _____

ii. _____

D) State one example of traditional means of communication.

_____

37. A) Define the term drama.

_____

_____

_____

B) Name any two types of drama.

i. _____

ii. _____

C) Explain any two importance of drama.

i. _____

ii. _____

38.

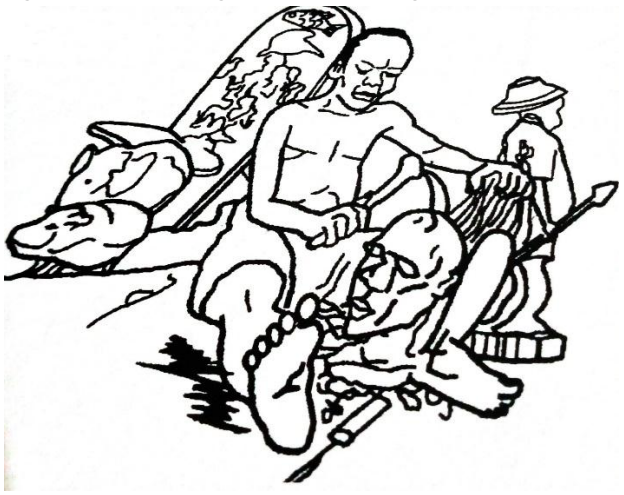

A) Figure below is diagram showing a man doing an artistic activity.

i. Name the artistic activity.

_____

ii. Mention any two materials that are used in the artistic activity.

_____

_____

iii. State any two products that could be made in the artistic activity.

_____

_____

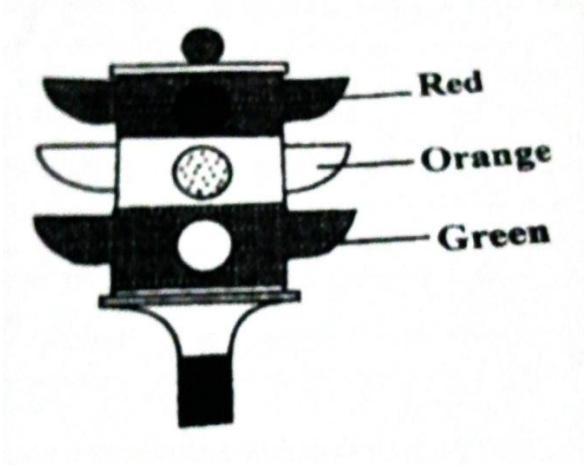

B) Figure below is a diagram showing a modern way of communication.

i. What message is conveyed by the green color?

_____

ii. Mention any two artistic items used in the kitchen.

_____

_____

39.

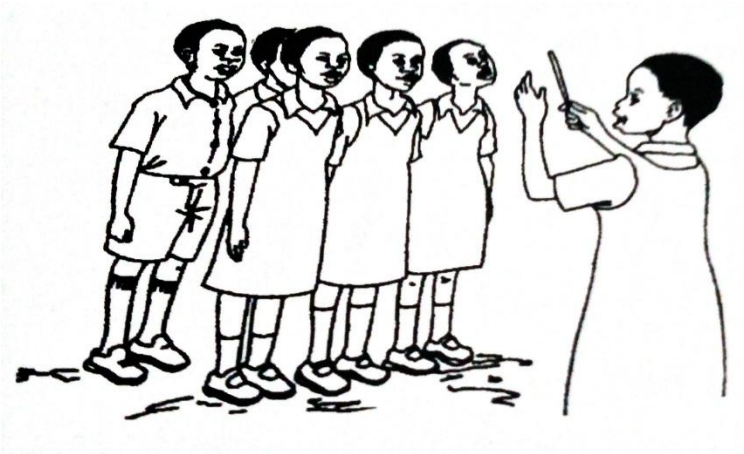

A) Figure below is diagram showing an artistic performance.

i. Name the artistic performance.

_____

ii. Mention any two messages which could be conveyed by the artistic performance.

_____

_____

B) Give three reasons why animals and people move at different speeds and heights.

i. _____

ii. _____

iii. _____

C) Write three ways how tempo can be established.

i. _____

ii. _____

iii. _____

D) In a game of football what are the uses of the following cards?

i. Yellow card

_____

ii. Red card

_____

Study diagram below and answer question 40.

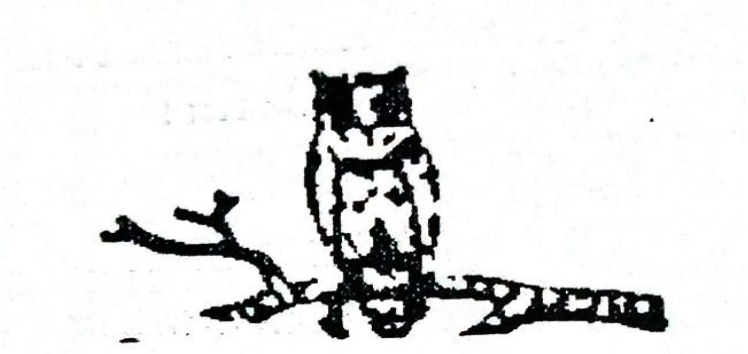

40. A) Identify the living creature above.

_____

B) Which belief is associated with the animal above?

_____

C) Give two factors to consider when composing a song.

i. _____

ii. _____

D) State two advantages of carrying out a market a research.

i. _____

ii. _____

End of question paper